Use a number line to help you to solve these problems.

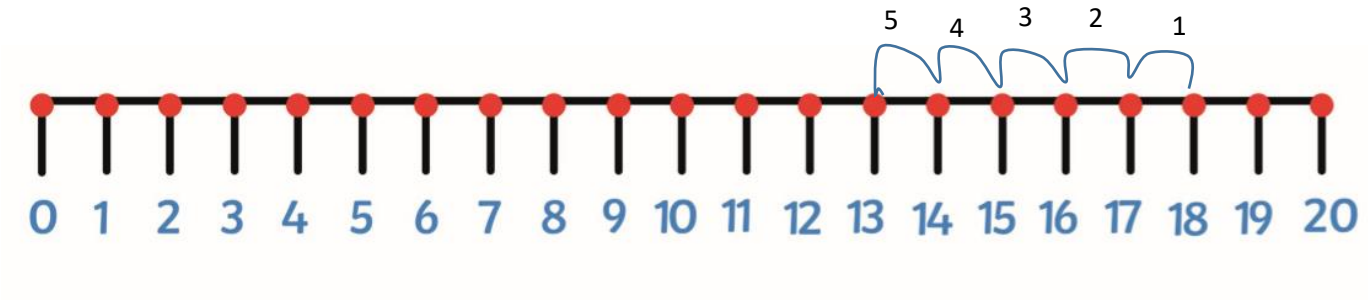

Molly had 18 boxes. She gives some to Chase. Molly has 13 boxes left. How many boxes did Molly give to Chase?

18 - ? = 13
18 – 5 = 13

Megan had 17 books. Megan gives some of her books away. Megan has 11 books left. How many books did Megan give away?

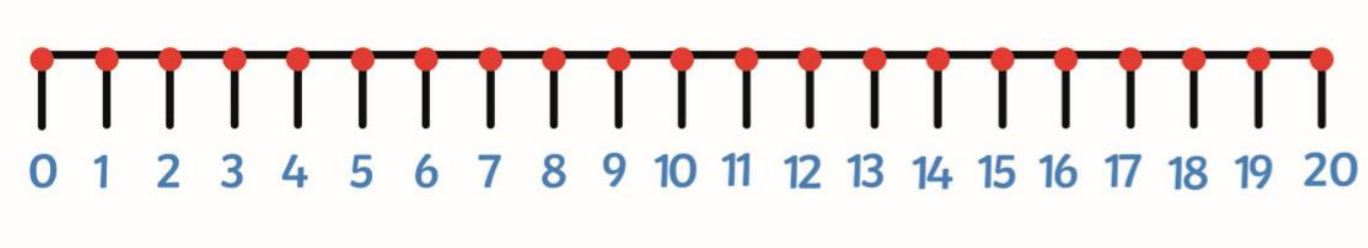

Grace has 16 sweets. She shares her sweets with her friends. Grace has 14 sweets left. How many sweets did Grace share?

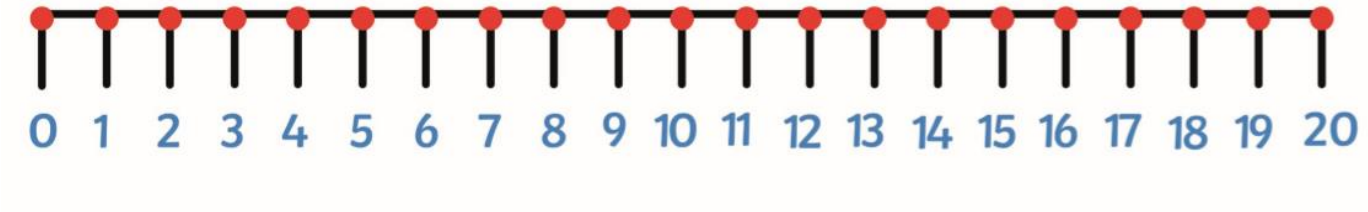

Frankie has 14 footballs. He gives some footballs to his friends. Frankie has 11 footballs left. How many did he give away?

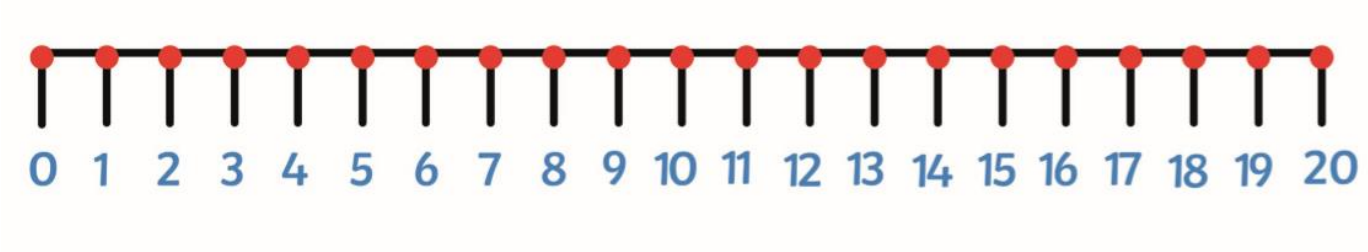

Kieran has 19 pencils. He gives some pencils to his friends. Kieran has 15 pencils left. How many did he give away?

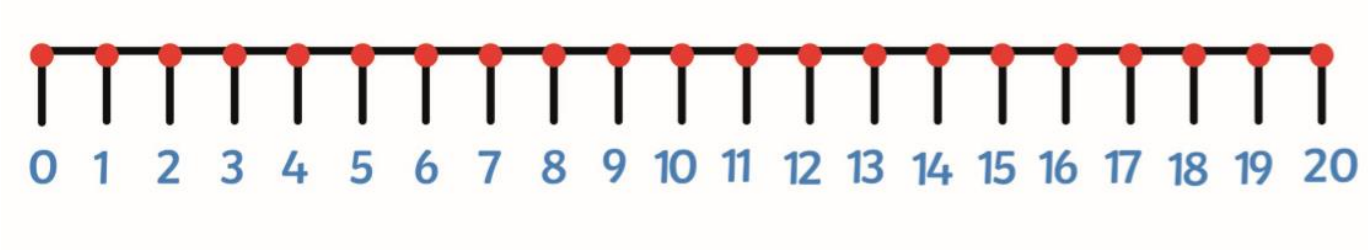